Prénom .....

Date .....

Complète.

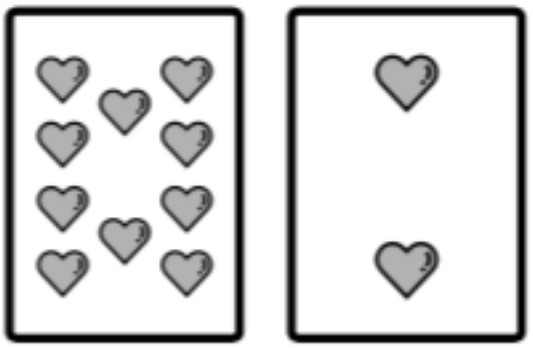

..... + ... = ...

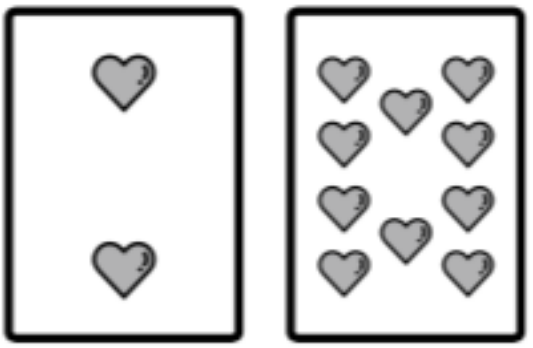

..... + ... = ...

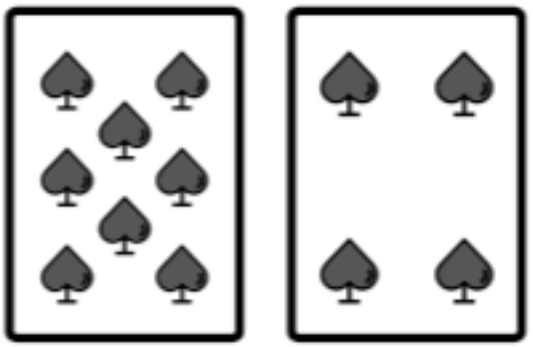

..... + ... = ...

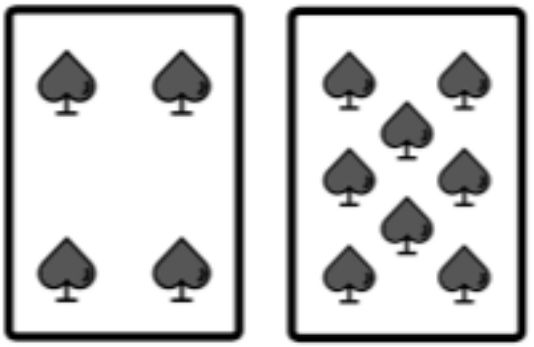

..... + ... = ...

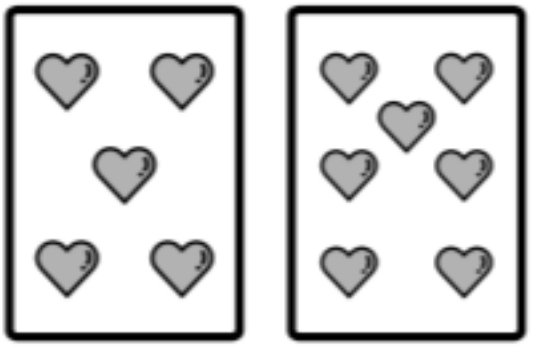

..... + ... = ...

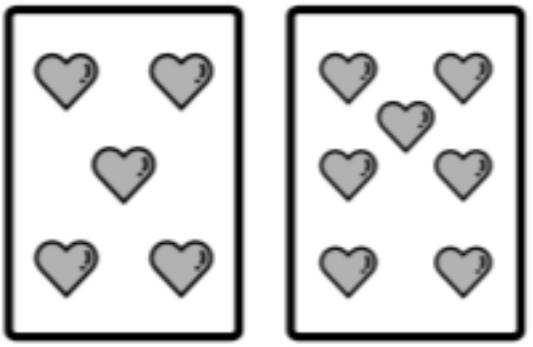

..... + ... = ...